Name _____ Date _____

1.

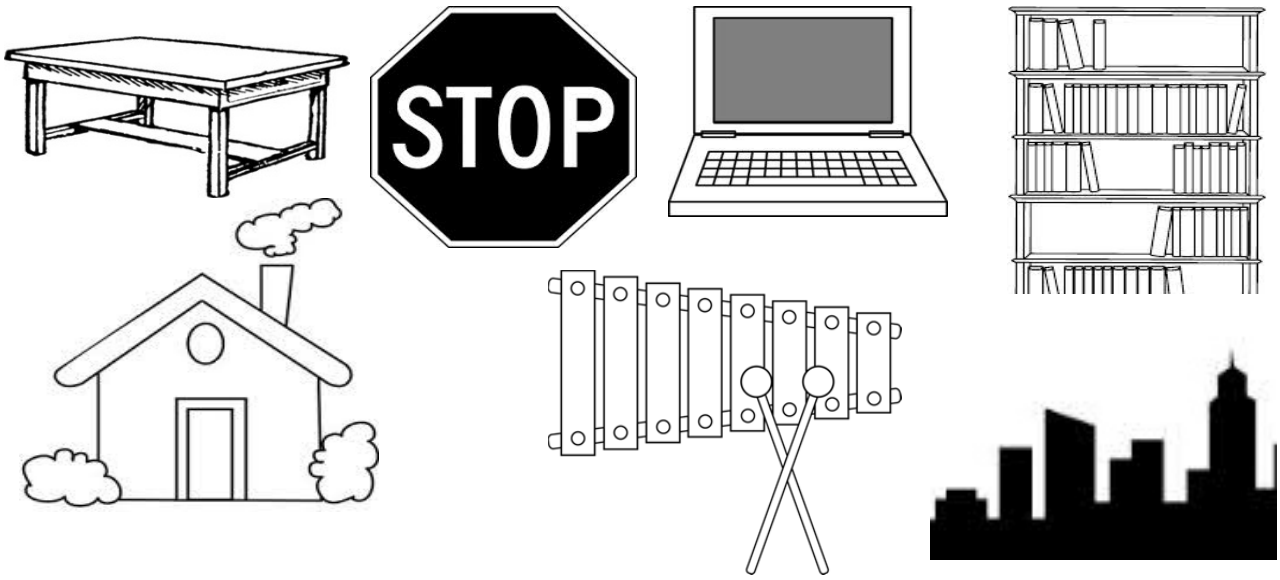

On each object, trace at least one pair of lines that appear to be perpendicular.

2. How do you know if two lines are perpendicular?

3.

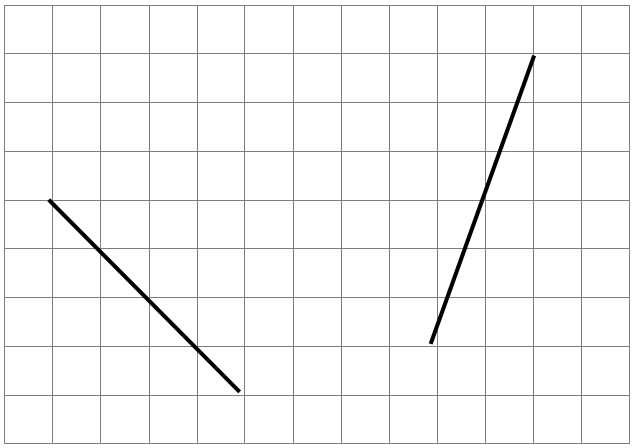

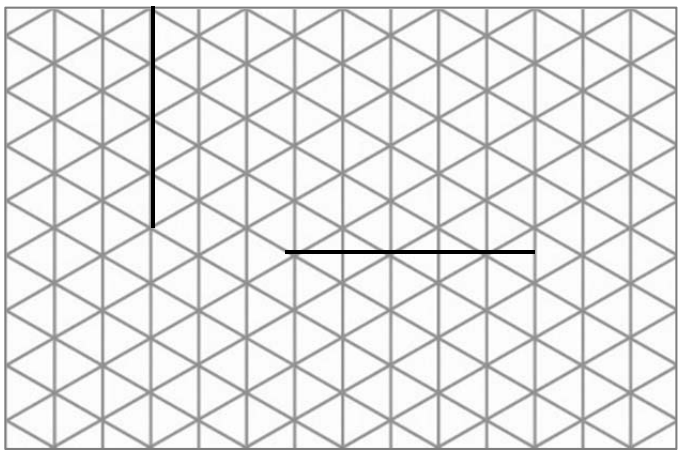

In the square and triangular grids below, use the given segments in each grid to draw a line that is perpendicular using a straightedge.

© 2013 Common Core, Inc. Some rights reserved. commoncore.org
This work is licensed under a Creative Commons Attribution-NonCommercial-ShareAlike 3.0 Unported License.

4. Use the right angle template that you created in class to determine which of the following have a right angle. Mark each right angle with a small square. For each right angle you find, name the corresponding pair of perpendicular lines. (See 4(a) for one example of this.)

a.

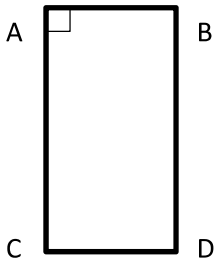

$\overline{AB} \perp \overline{BD}$

b.

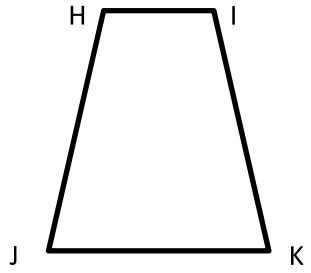

c.

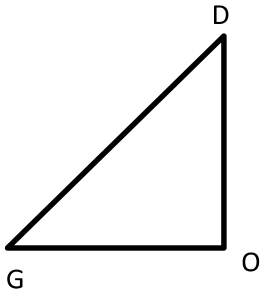

d.

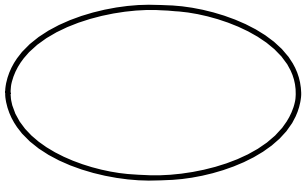

e.

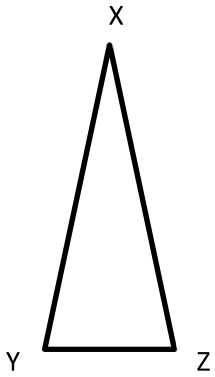

f.

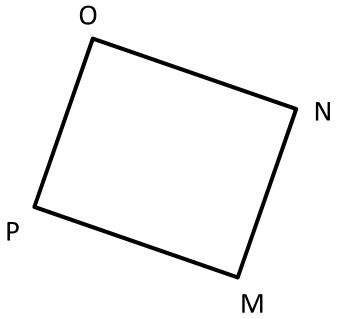

g.

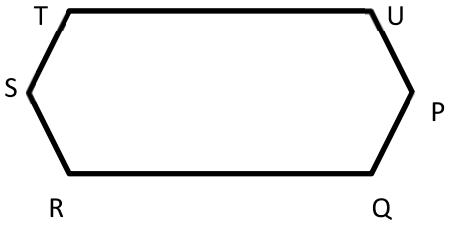

h.

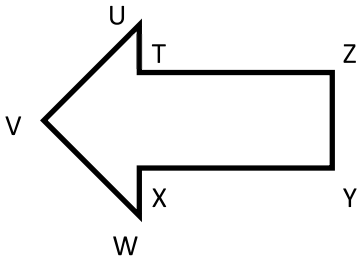

© 2013 Common Core, Inc. Some rights reserved. commoncore.org
This work is licensed under a Creative Commons Attribution-NonCommercial-ShareAlike 3.0 Unported License.

5.

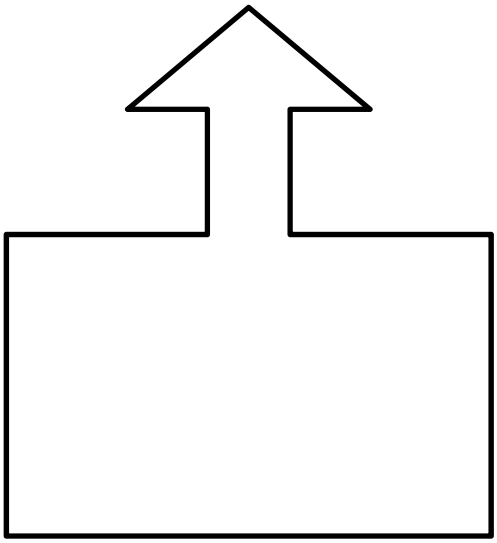

Use your right angle template as a guide and mark each right angle in the following figure with a small square. (Note that a right angle does not have to be inside the figure.) How many pairs of perpendicular sides does this figure have?

6. True or false? Shapes that have no right angles also have no perpendicular segments. Draw some figures to help explain your thinking.

© 2013 Common Core, Inc. Some rights reserved. commoncore.org
This work is licensed under a Creative Commons Attribution-NonCommercial-ShareAlike 3.0 Unported License.